Unit – K3
Refraction + Colour

Form Group 8_0

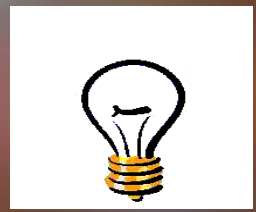

5th June 2007

THE LAW OF REFLECTION

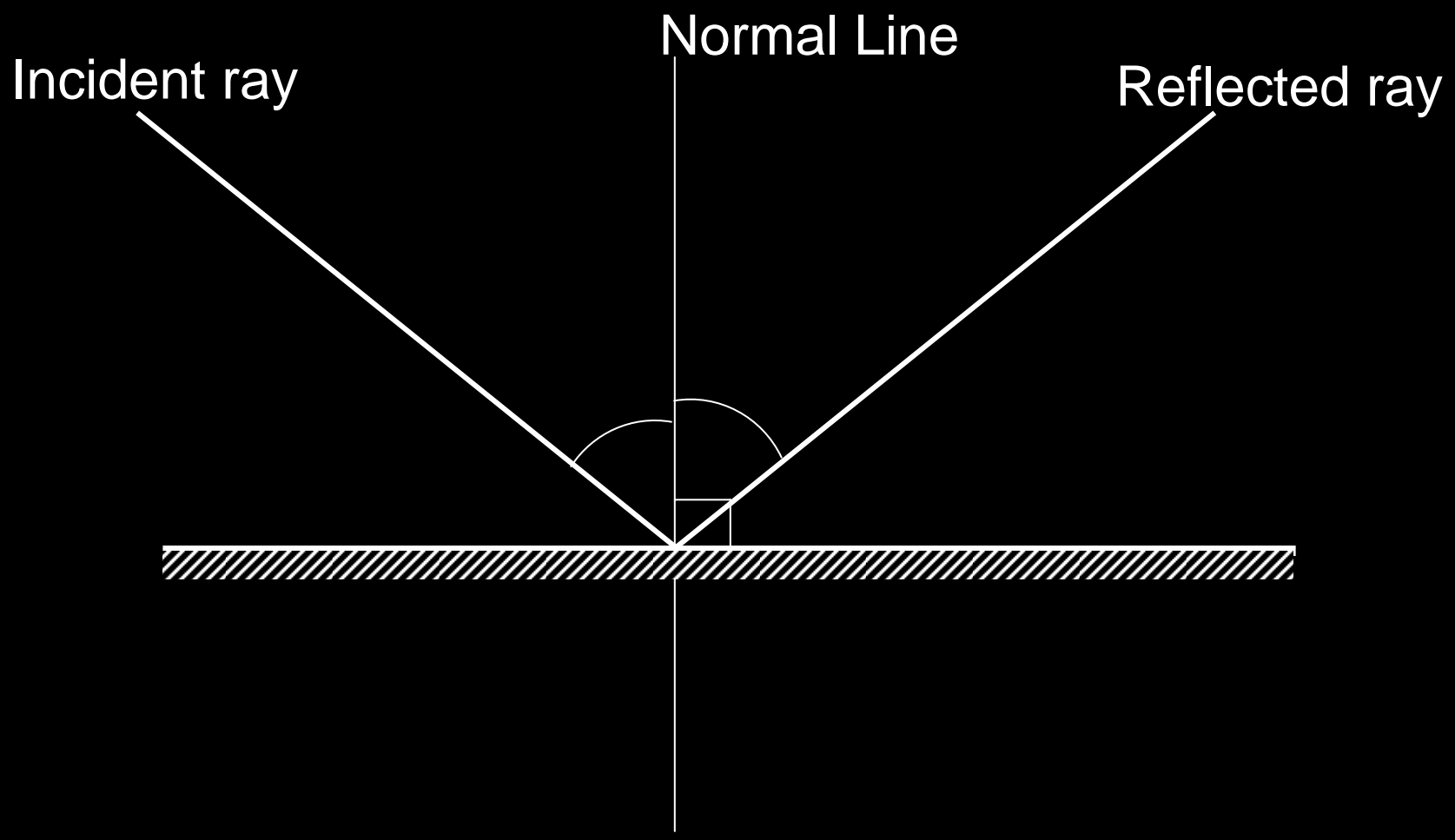

The Angle of Incidence = The Angle of Reflection

Bending Light...

The speed of light waves depends on the material they are travelling through.

air = fastest	glass = slower	diamond = slowest

If light waves enter a different material (e.g. travel from glass into air) the speed changes.

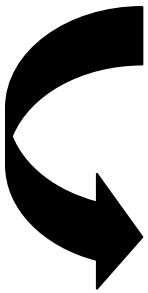

This causes the light to bend or **refract.**

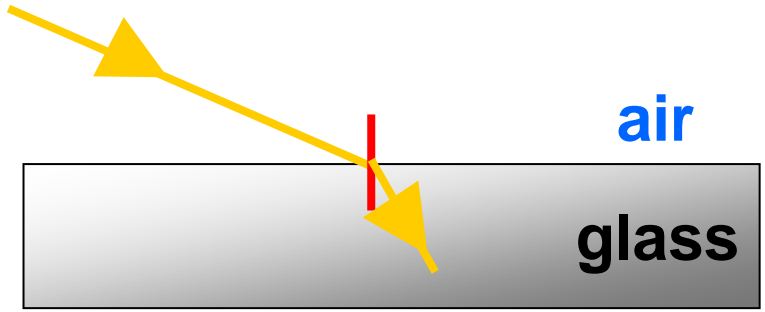

Refraction investigation

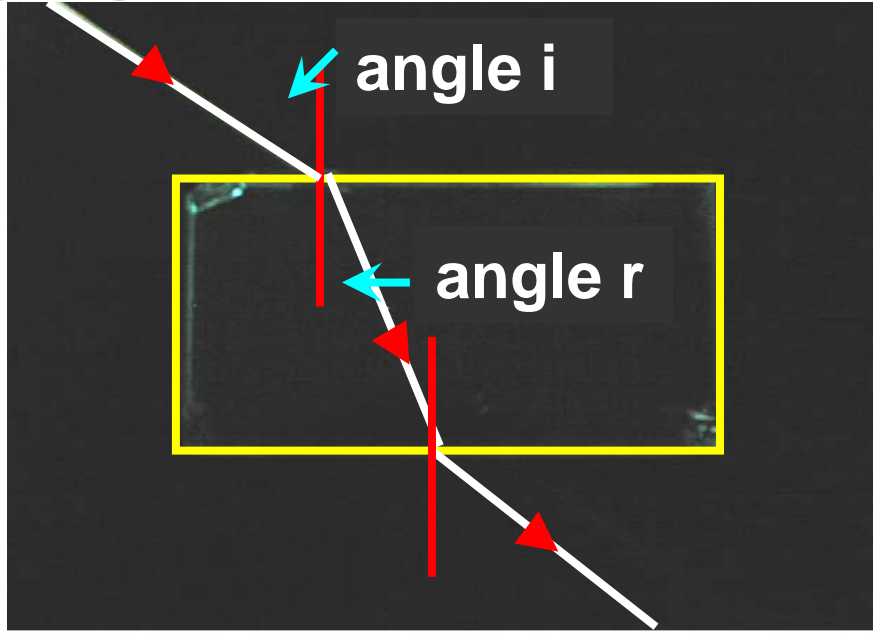

1. Place a rectangular glass block on a sheet of paper and draw around it.

2. Draw a normal line (at 90º) along the top surface of the block.

3. Shine rays of light with incident [i] angles of 30º, 60º and 0º into the block, making sure they all hit where the normal line crosses the glass surface.

   Measure angle ‘r’ each time and record the results.

Splitting white light with a prism

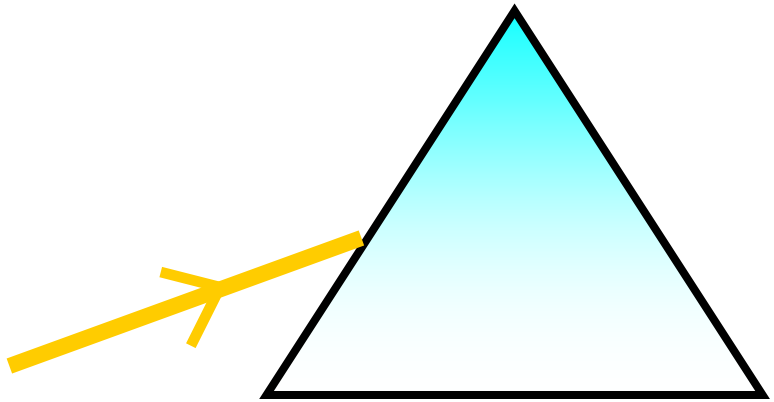

Shine a ray of bright white light at a prism and move the prism until colours appear.

Splitting white light into colours

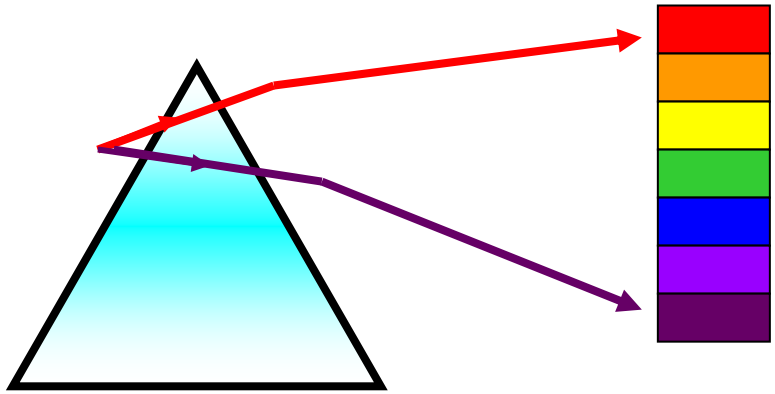

A prism splits a ray of white light into a spectrum of colours.

This is known as **dispersion**.

When white light is split, the colours always follow the same order.

Use this phrase to remember the order of colours:

Richard Of York Gave Battle In Vain

Dispersion

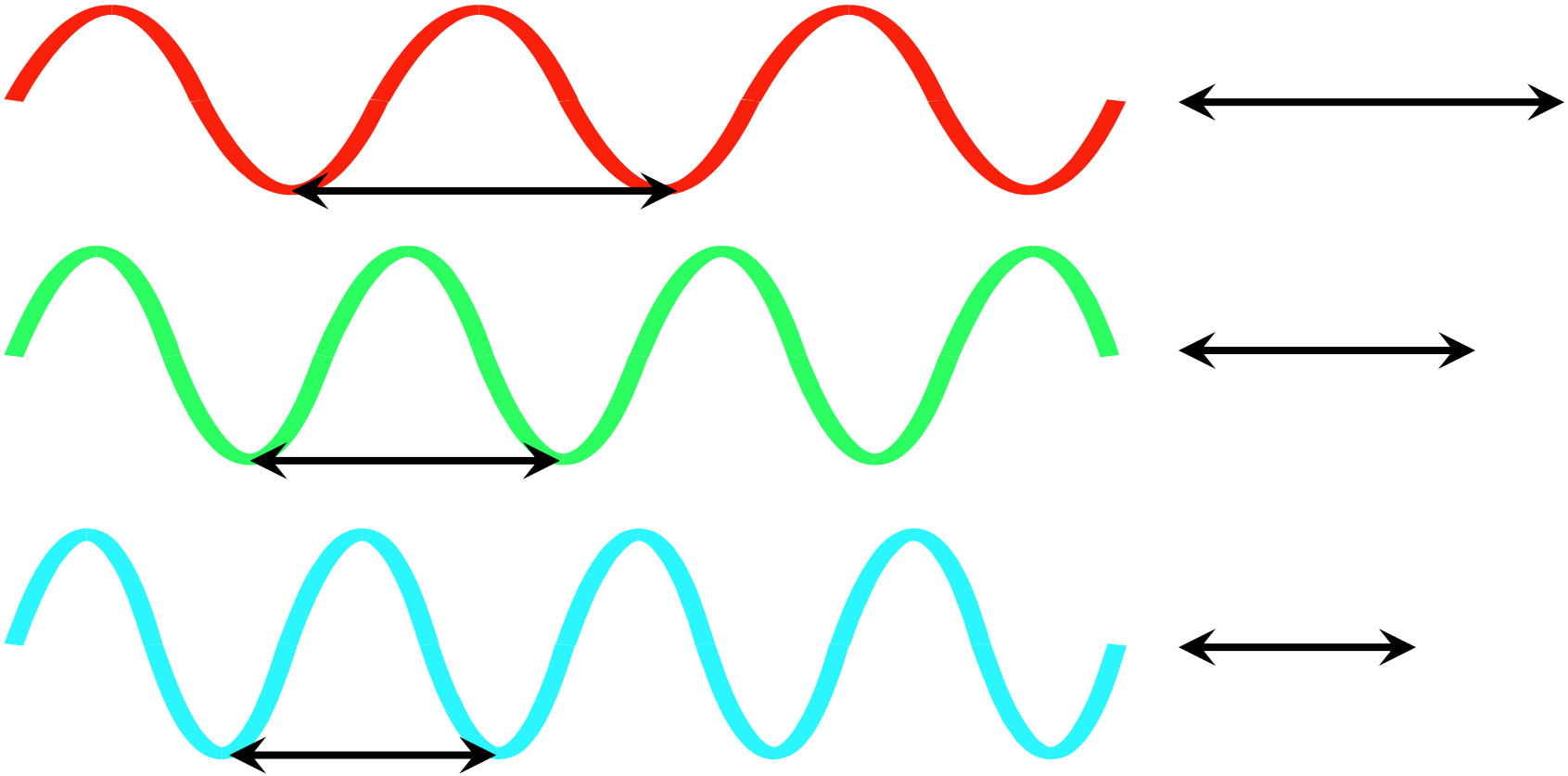

Each of the colours of the spectrum [ROYGBIV] has a slightly different **wave**. What is the difference?

Each colour has a different wavelength (λ).

The different colours of light have different wavelengths, this means they are bent (refracted) by different amounts.

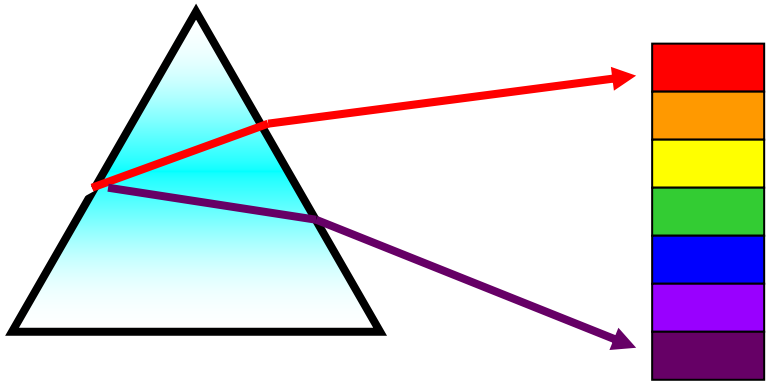

Which colour is refracted the most?

Red light is refracted least because it has the longest wavelength.

Violet light is refracted the most because it has the shortest wavelength.

Newton’s disc

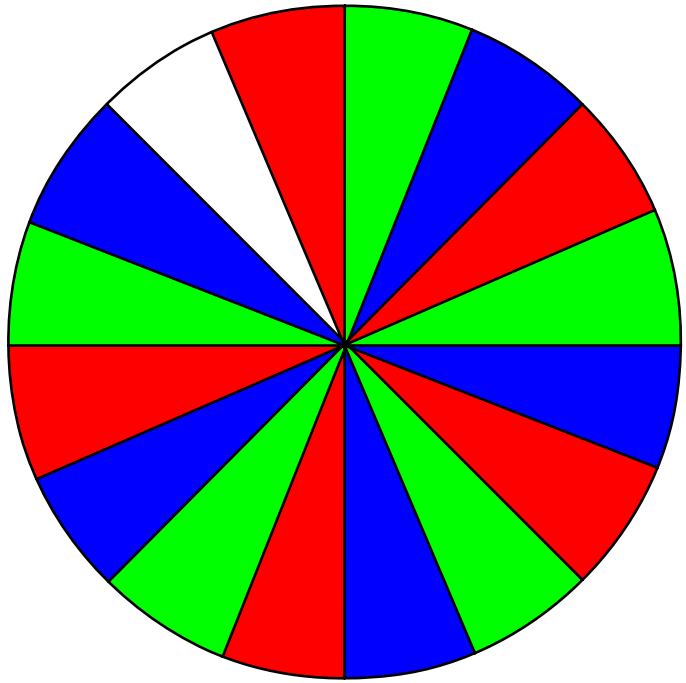

Colour in a paper or card circle with the colours of the spectrum.

Using string or a pencil spin your disc around.

What do you predict you will see?

What did you observe?

What does this tell you?

Newton’s disc animation

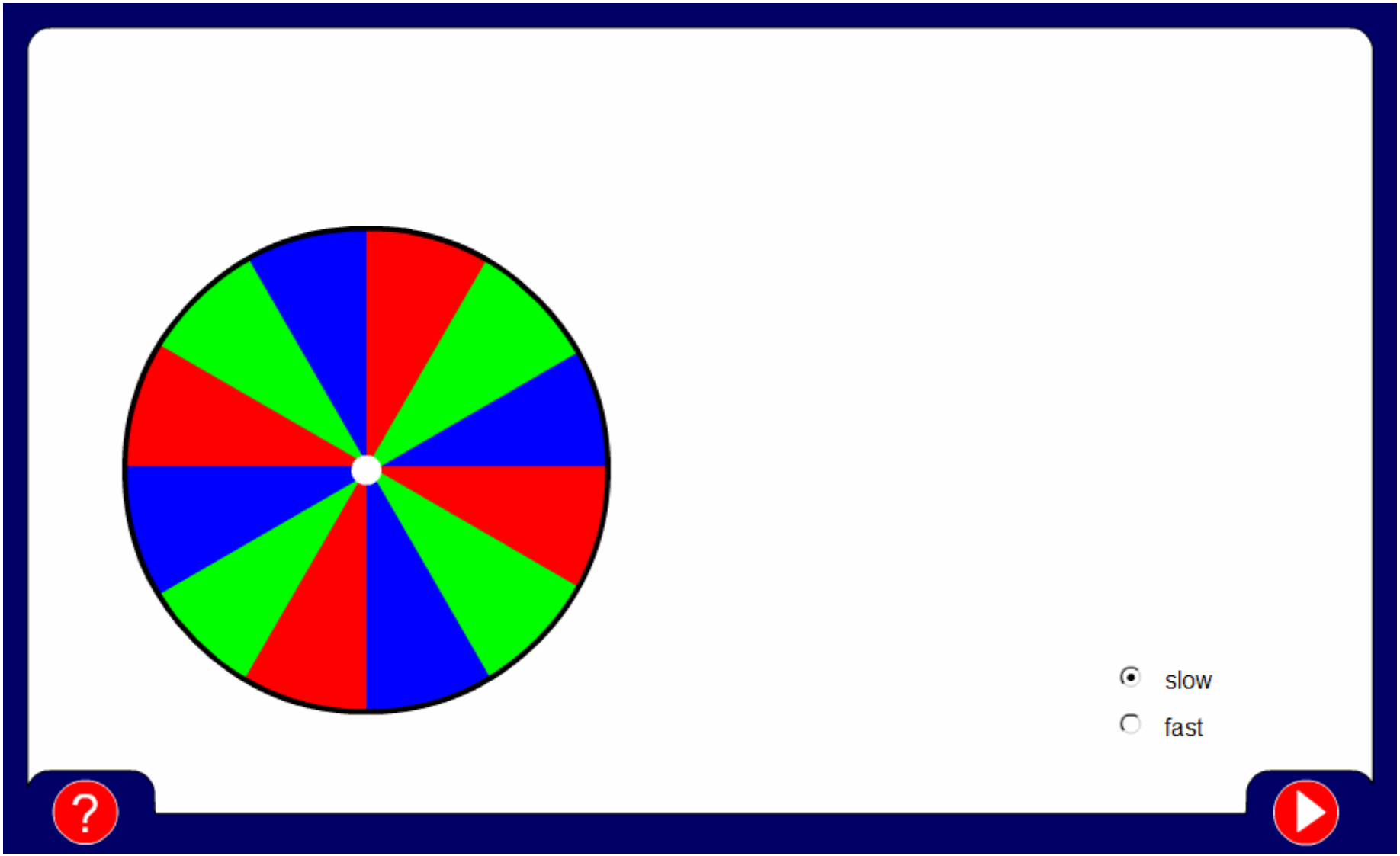

Colours of the spectrum

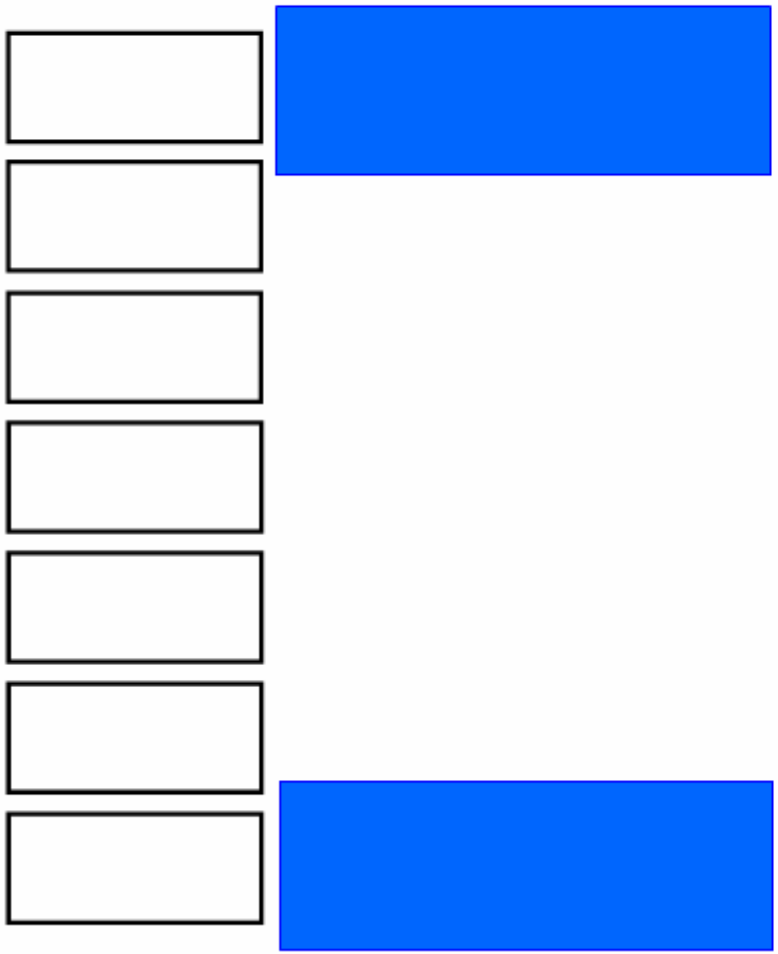

Complete the diagram of the spectrum by dragging the colours and the labels to the correct box.

Violet

Red

Green

Yellow

Indigo

Orange

Blue

Long wavelength, refracted the least

Short wavelength, refracted the most