Reflection

W.A.L.T

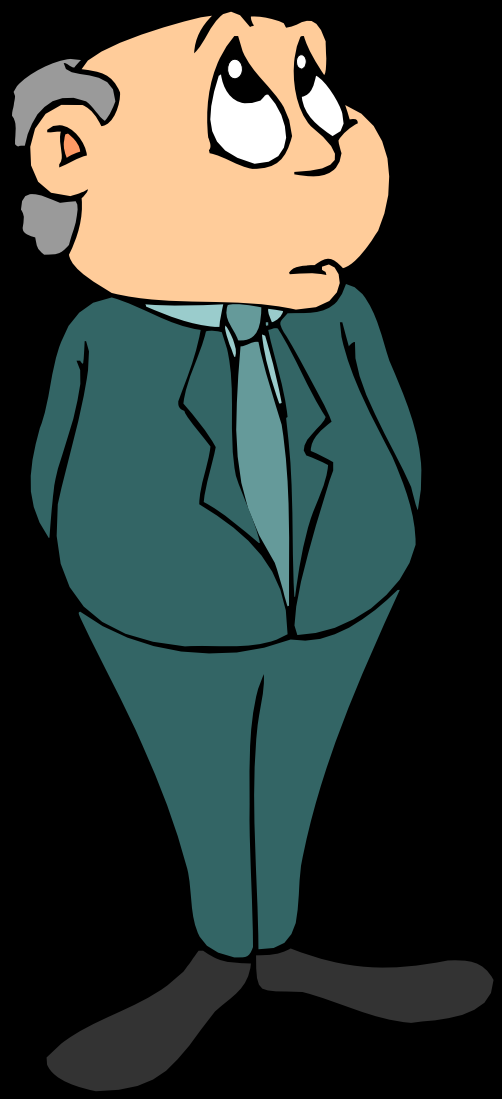

W.I.L.F

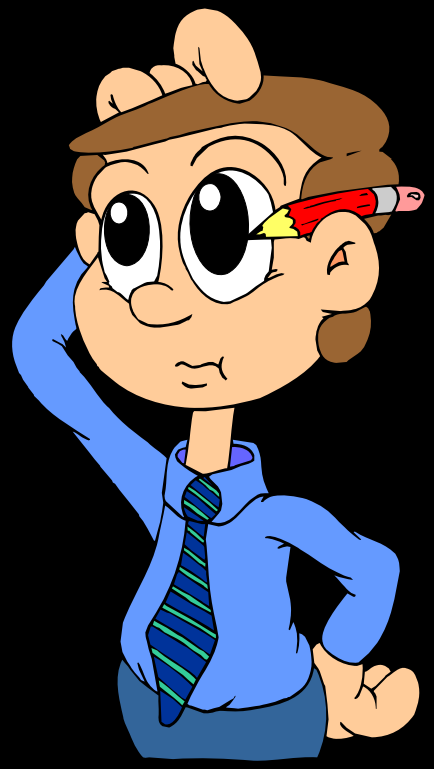

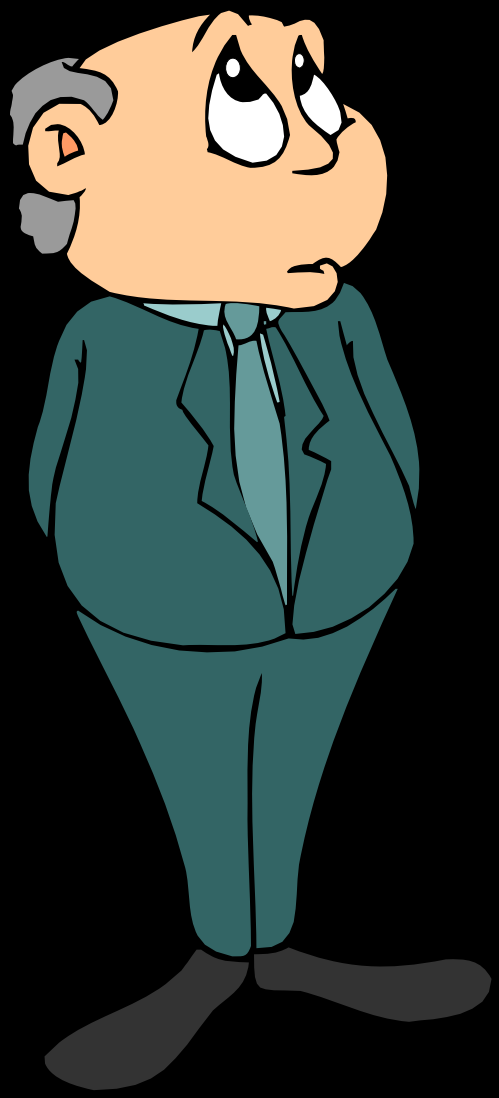

W.A.L.T

We Are Learning Today…..

about how light is reflected and how to predict and measure this.

W.I.L.F

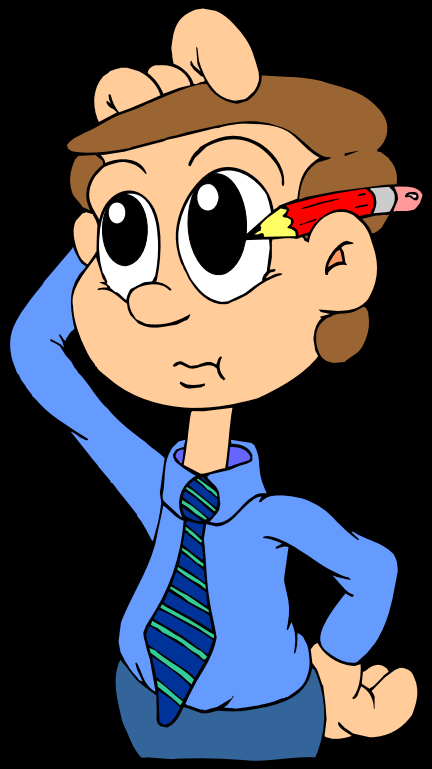

What I'm Looking For….

is for all pupils to be able to predict and record measurements caused by the reflection of light

What is reflection?

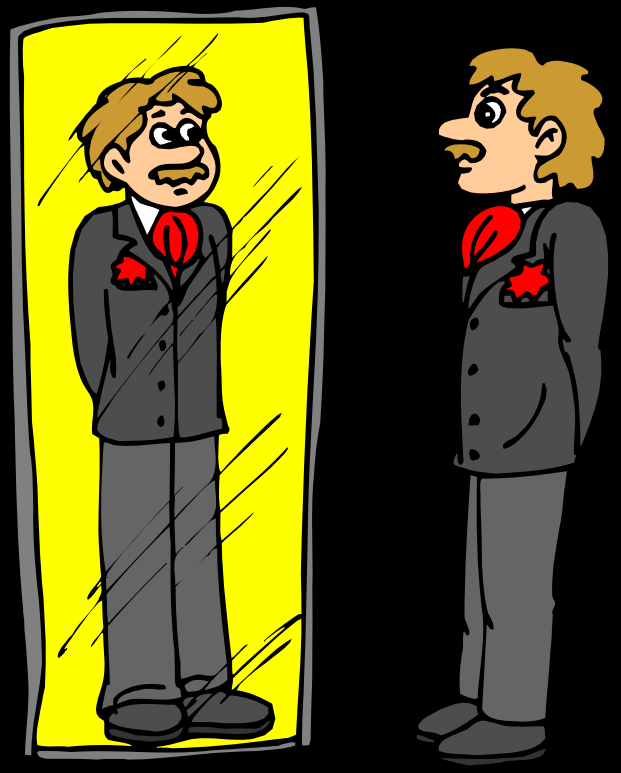

Look in a mirror....

What do you see?

What is reflection?

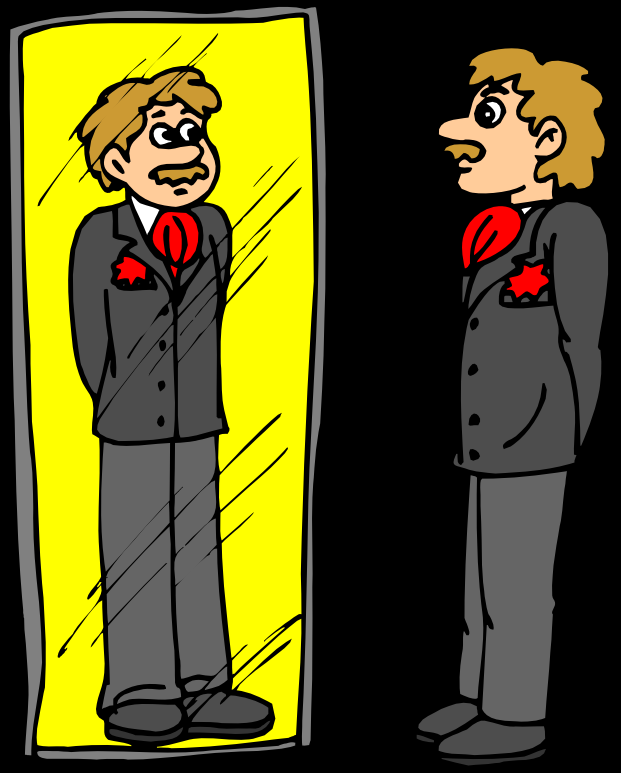

The image formed is

1. the same way up as you
2. the same size as you
3. as far behind the mirror as you are in front

So what is different?

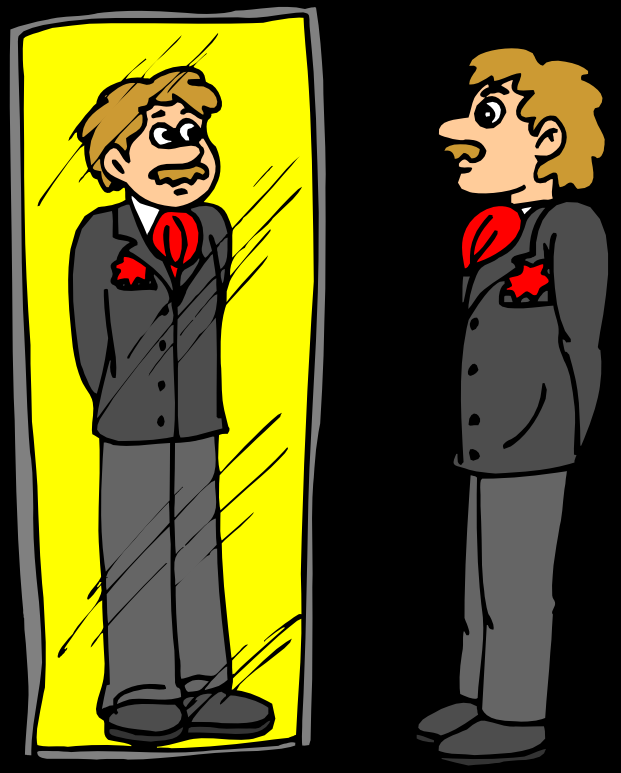

The image formed is

Back to front!!!!

Examples of reflection in action

Reflected Light...

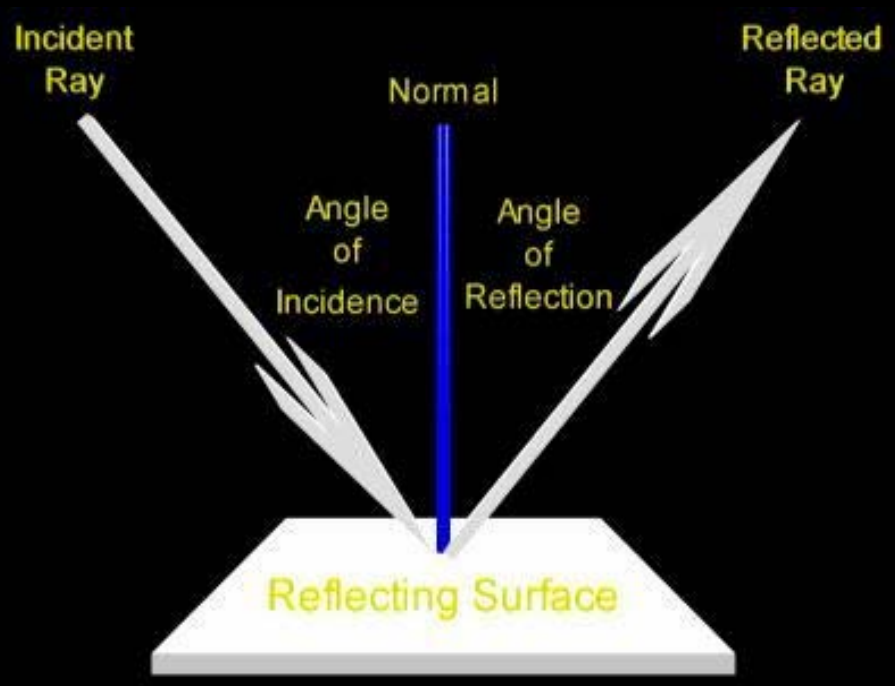

- When a light reflects off a surface, you can predict where it will go. We can use a thin beam of light that we call **RAY**.

- The arrows show the direction of the light.
- The angle between the ray and the mirror is the same for the i and r ray.

Practical Activity...

1. **Title:** "Experiment to investigate the reflection of light".

2. **Apparatus :** Write the name of all the material that you used during the experiment.

3.

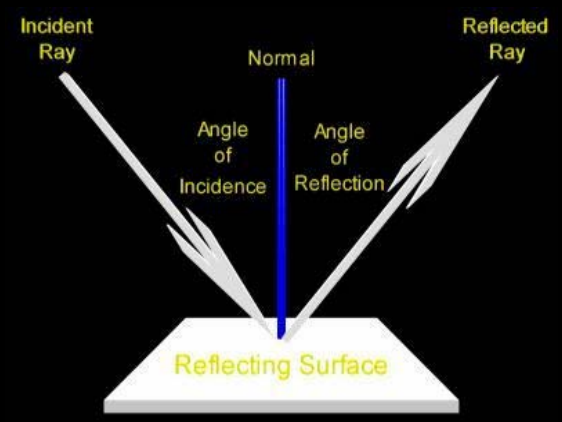

Diagram : Stick the diagram in your book.

4. **Method :** describe step by step how you did the experiment.

Reflection ?

4. Results: Your results presented in a table.

i °	r°
20	
40	
60	

Important : Measure your angles of reflection and put them in the table.

5. Conclusion: Say what have you learnt from doing the experiment.

Completing the answers

1. Light is reflected from many surfaces.

2. **The law of reflection is:**

angle of incidence (i) = angle of reflection (r)

3. Pale and shiny surfaces are good reflectors, dark and rough surfaces are not.

4. Most surfaces scatter light when they reflect it.